NID (UG) Original 2009 Test Paper

Student Name _____

Centre _____ Date _____

Batch Day _____ & Time _____

Time: - 3 hrs. Total marks: - 100

Q.1.1.

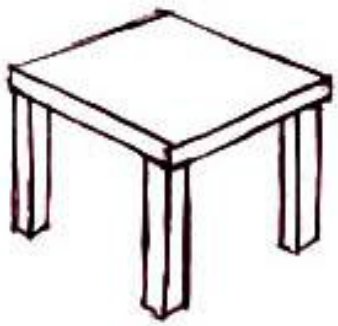

Draw human form in relation with the given object in sitting posture. **(9 marks)**

Q.1.2.

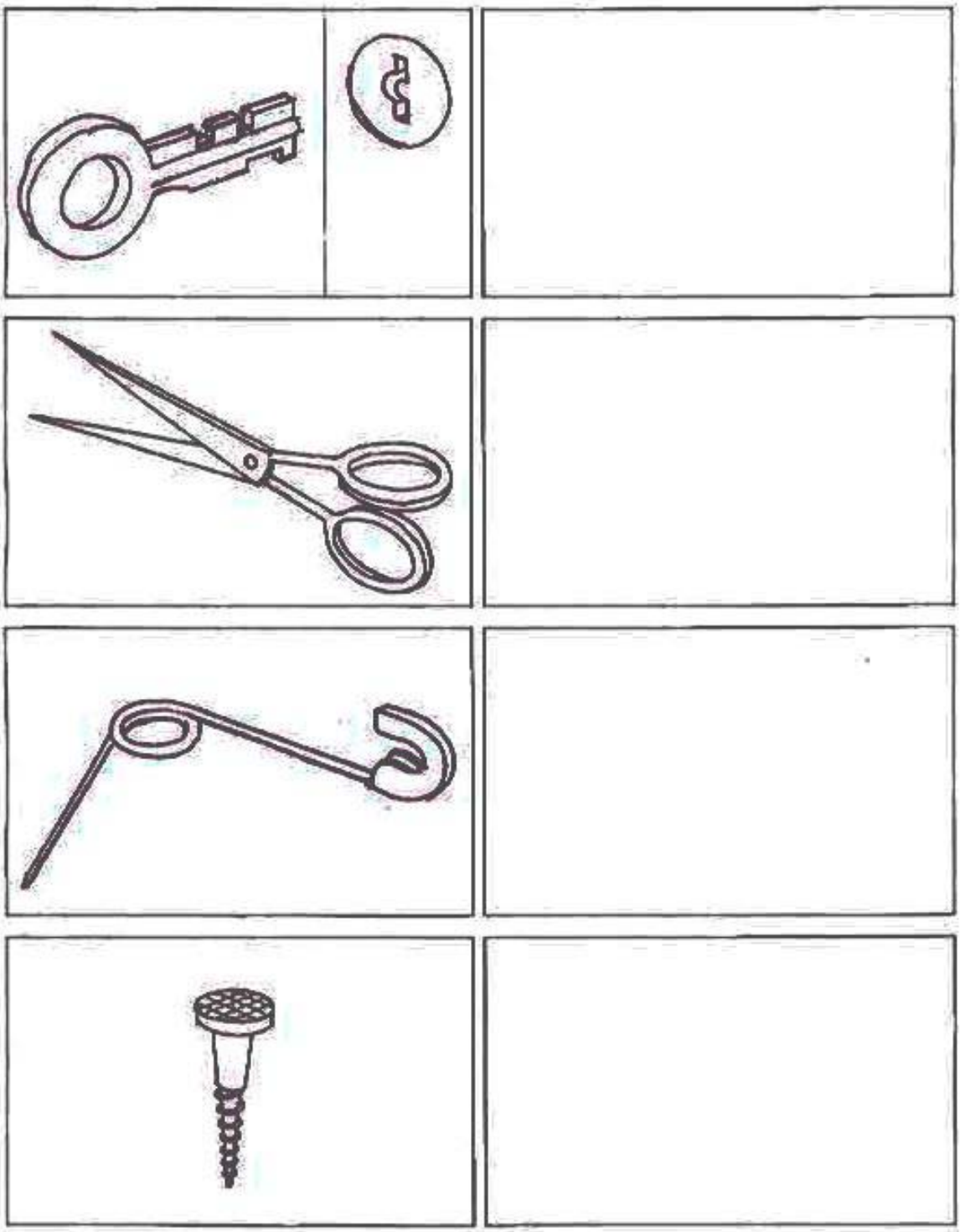

Analyse the objects .in the drawing and redraw the correct drawing with details. **(6 marks)**

Q.1.3.

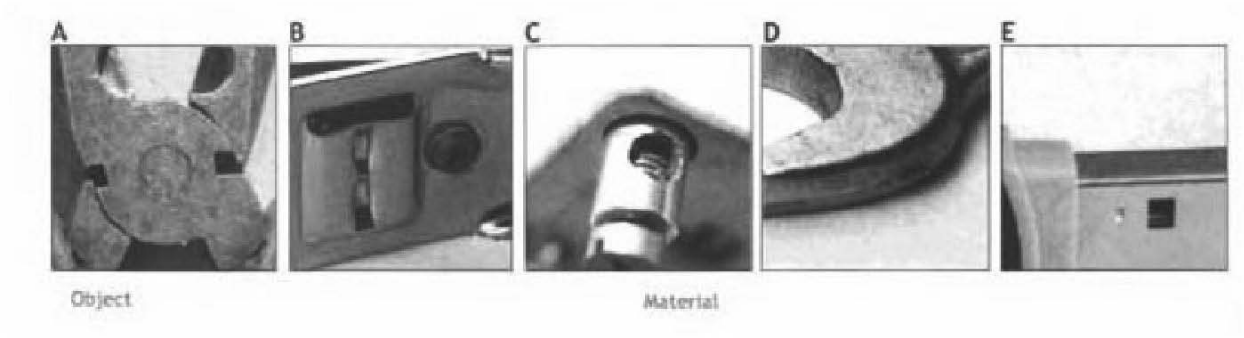

A. Identify THREE objects fr om the given i mage & write about the material of the 3 o bjects. **(3 marks)**

_____ _____ _____ _____

_____ _____ _____ _____

_____ _____ _____ _____

_____ _____ _____ _____

Q.1.3.B. Visualize a nd draw any ONE complete o bject from above. **Use A4 size paper.** **(6 marks)**

Q.1.3.C. Give three different uses of the drawin g you have dra wn in Q 1.3.B.apart from its intended use through ske tches and tex t. **Use A4 size paper.** **(6 marks)**

Q.1.4

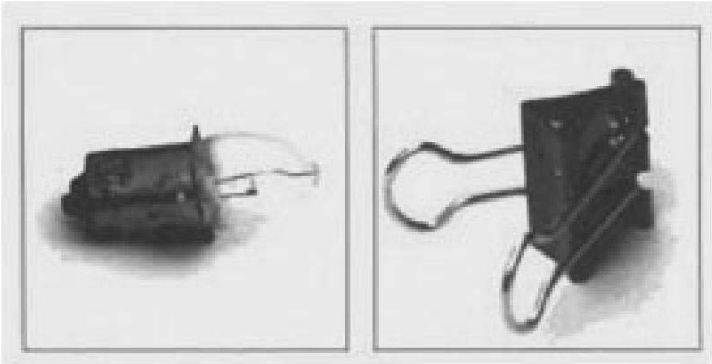

From the given two objec ts below imag ine ONE OBJECT to be 100 times larger an d suggest THREE diff rent uses of t he enlarged o bjects through sketches supp orted by text. **(6 marks)**

Use A4 size paper.

Q.1.5 Make a COMMUNICATION poster to en courage WAL KING. **Use A4 s ize paper.** **(9 m arks)**

Q.2.0

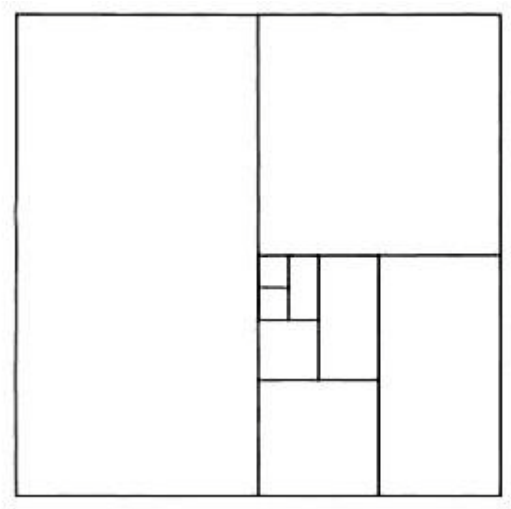

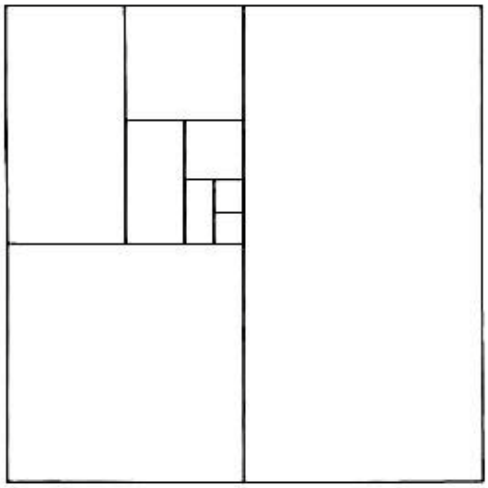

Select TWO themes and colour the given form and give reason for the choice of Colour Palette **(7 marks)**

1. Summer Holiday
2. Railway Station
3. Village Festival
4. Spicy Food
5. Arctic Zone

_____

_____

_____

_____

_____

_____

_____

_____

Q.3.0

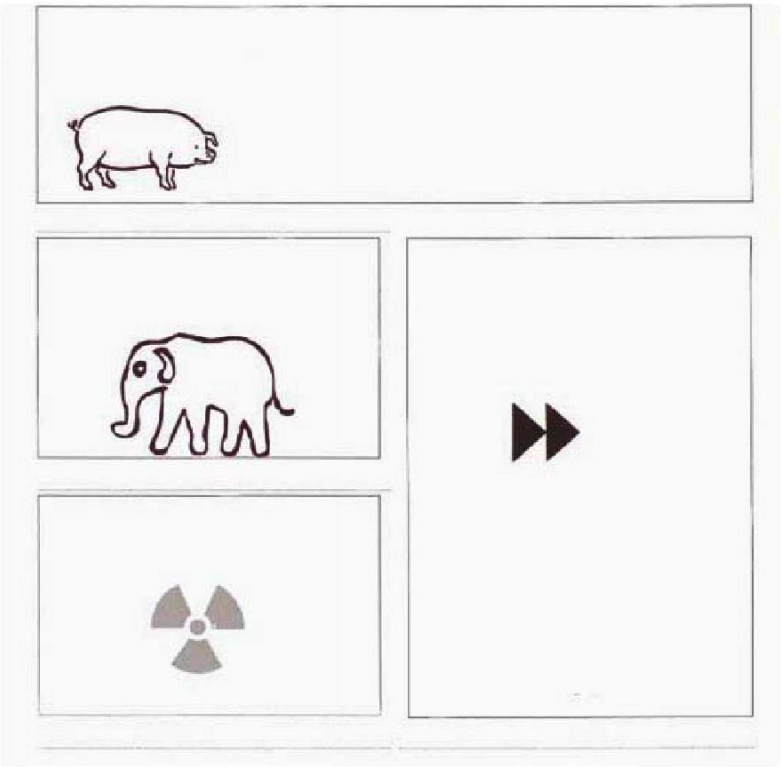

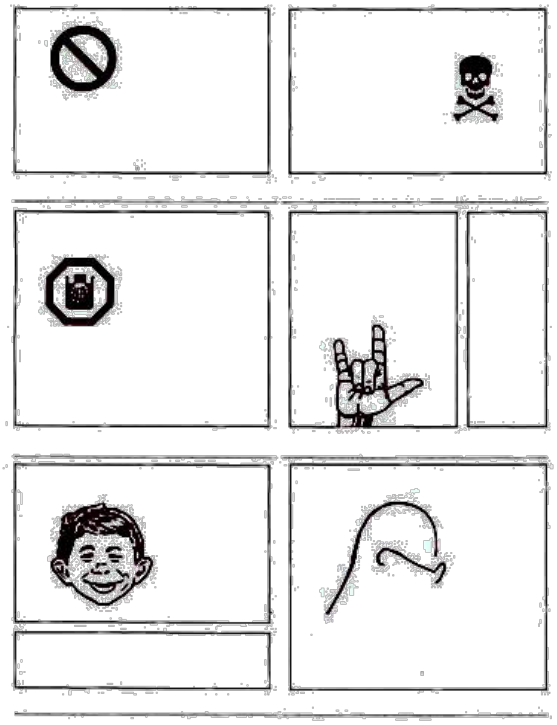

There are 1 0 frames with images given below. Find th e appropriate word (from thos e given below) for any FIVE i mages and write it down un er the related frame (think of the current ima ge as an incom plete image). **(8 mar ks)**

Now visualize and illustra te an appropriate composition along with the existing image within t he frame usin g line drawing conveying the meaning of th e word chosen for each fra me.

Dumb	Life	Glutton	Air	Spirit	Chemical
Frenzy	Clo wn	Fear	Toleran ce	Hatred	Disease
Narcotic	Lun atic	Meltdown	Fan	Electric	Solid
Stupid	Piracy	Signal	Trap	Heavy	Joy

Q.4. Answer any 6 out of the 8 questions below. **(12 marks)**

Answer should be strictly confirmed to the space given for the each question. (All question carry equal marks)

Q.4.1 What is Tsunami?

_____

Give your view on news paper report titled. "The primitive tribes of Andaman & Nicobar islands Escape Tsunami"?

_____

Q.4.2 State one each recent incidents / event related to:

"Right to Information" _____

_____

_____

"Right to Education" _____

_____

_____

"Right to Life" _____

_____

_____

Q.4.3 What is special significance of recent verdict of the 2008 United State Prudential Elections?

_____

_____

_____

Q.4.4 Guess the relation between “Boifuels” and “Food Security”.

_____

_____

_____

Q.4.5 Define “Recession” & “Inflation”.

_____

_____

_____

Q.4.6 State how “Tomato” prices are affected by monsoon and/or floods?

_____

_____

Q.4.7 What is the relation between food habits and dental care?

_____

_____

Q.4.8 Guess why monkeys don’t need to brush their teeth?

_____

_____

Q.5.0 List at least 5 Nobel prize winners as well as Olympic individual medal winners from India along with their subjects / fields. **(2.5 marks)**

Winners:	Subject s / Fields:
_____	_____
_____	_____
_____	_____
_____	_____
_____	_____
_____	_____

Q.6.0 State five key criteria, which must be considered, if you were to design an exhibition for the blind. **(2.5 marks)**

_____

_____

_____

_____

_____

Q.7.0 State five key criteria, which must be considered, if you were to redesign public toilets. **(2.5 marks)**

_____

_____

_____

_____

_____

Q.8.0 Why Maldives "government has recently decided to divert a portion of the islands "tourist revenue into a sovereign wealth fund to buy a new homeland? **(2.5 marks)**

_____

_____

_____

_____

Q.9. ANSWER 14 OUT OF 18 QUESIOTNS GIVEN IN THIS TEST **(14 marks)**

1.

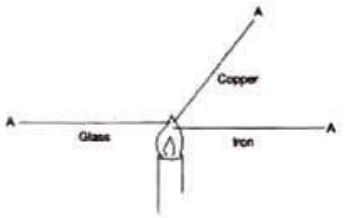

Which point A on these bars of equal length and thickness would get hottest first.

2. Which liquid would boil last?

A. Water
B. Mercury
C. Alcohol

Answer = ☐

3.

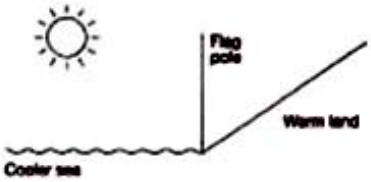

If a flag was raised on the pole, on which side would it fly?

A. The seaside
B. The landside
C. You cannot tell

Answer = ☐

4. If left in the sun, in which can will water lake longest to warm?

A. Shiny tin can
B. Mat black painted tin can

Answer = ☐

5.

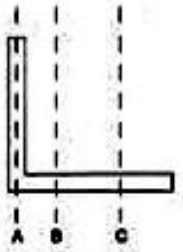

Which line is most likely to represent the center of gravity of the shape.

Answer = ☐

6.

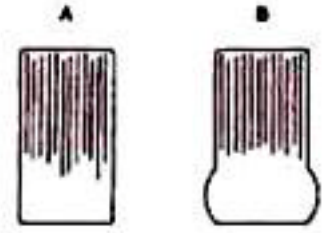

Which of the tyres is fitted to the vehicle carrying the greatest load.

A.
B.

Cannot tell

Answer = ☐

7.

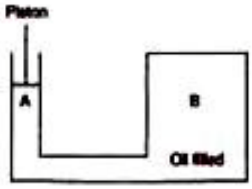

If the piston is depressed at which point is the oil subjected to the greatest pressure?

A.
B.

Answer =

All equal

8.

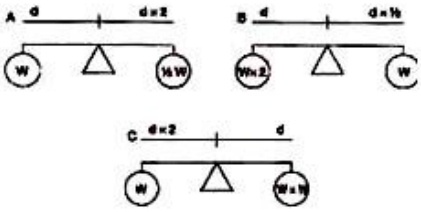

Which seesaw is in equilibrium?

Answer =

9.

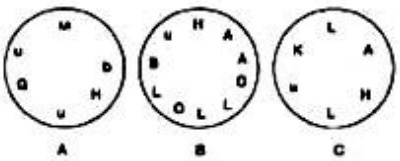

Find the circle that does not include a word.

Answer =

10.

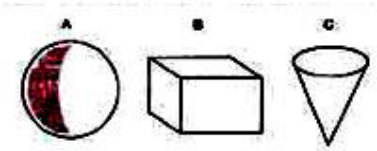

Which shape has the smallest surface area for a given volume?

Answer =

11.

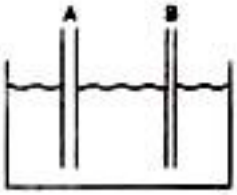

In which clean tube the water rise the highest?

A.
B.
C. The liquid with rise to the same level
D. The liquid will not rise at all

Answer =

12.

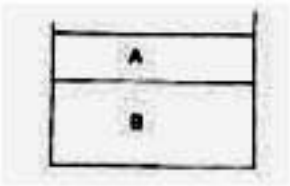

Which is petrol and which is ICE?

A. Petrol
B. Petrol
A. ICE
B. ICE

Answer =

13.

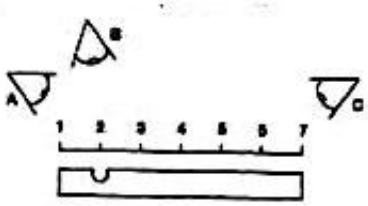

Which view point would be least prone to error?

Answer =

14.

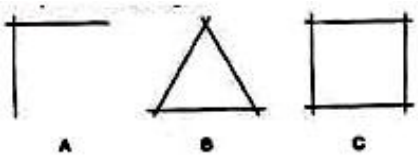

Which shape is the more rigid?

Answer =

15. Which is the least and which the most dense?

A. Ice
B. Water
C. Oil

Answer = ☐

16. Where is the pressure greatest, at the top, bottom or middle of a drum of water?

Answer = ☐

17.

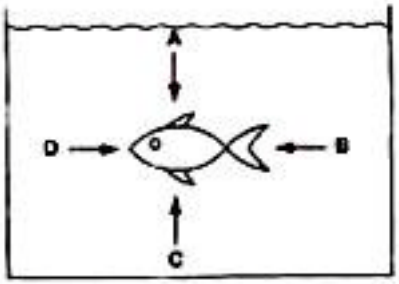

In which direction is the pressure greatest?

A.
B.
C.
D.

Answer = ☐

18.

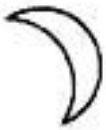

Is this shape concave or convex?

A. Concave
B. Convex
C. Both
D. Neither

Answer = ☐

Q.5.2.

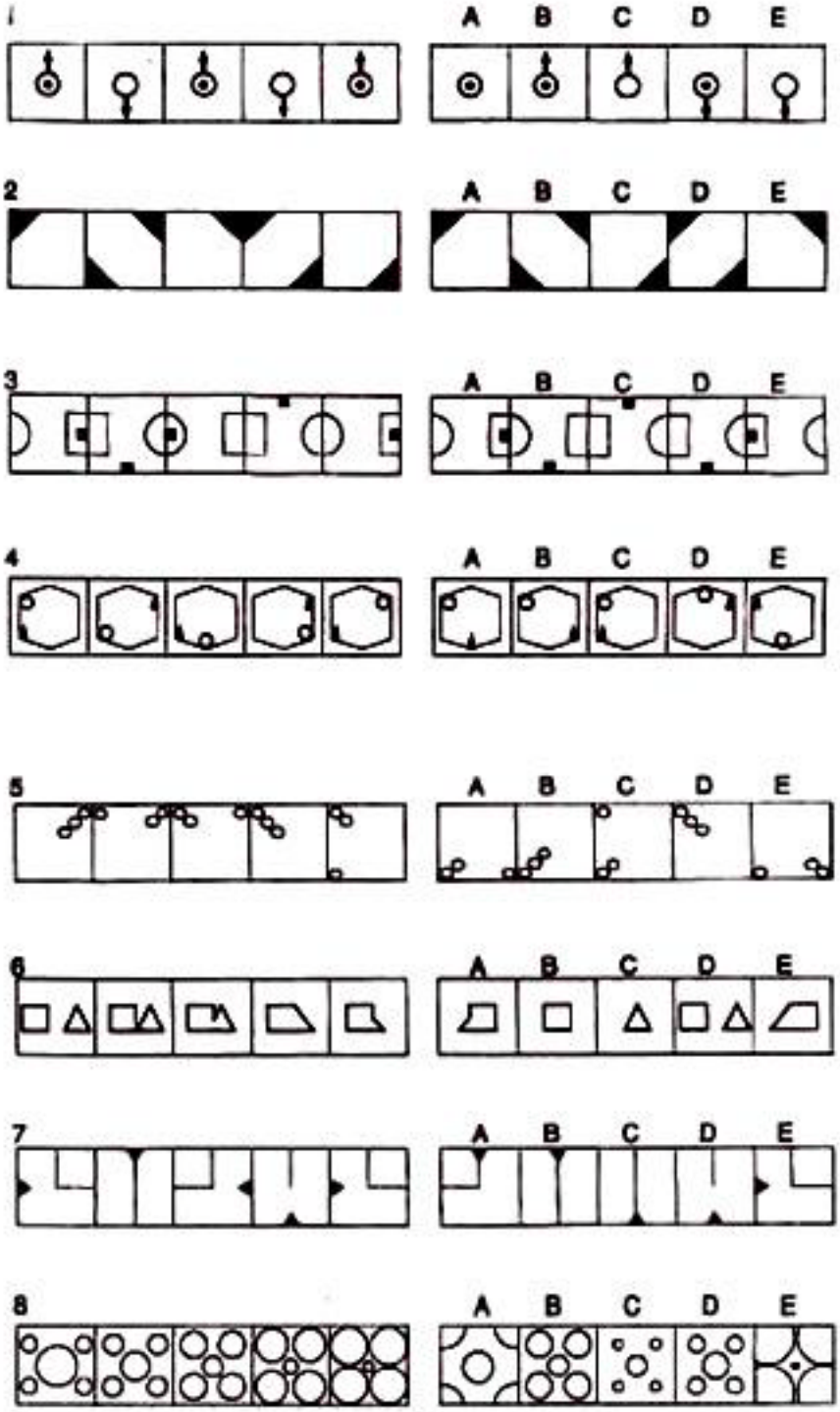

Each problem in this test consists of diagrams on the left side of the page, which follow a logical sequence. You are required to choose the next diagram in the series from the five options on the right side. Indicated your answer by ticking on the choice box which are named as A, B, C, D OR E. **(4 marks)**