Q. No. 1 – 25 Carry One Mark Each

1. Given a vector field $F = y^2xa_x - yza_y = x^2a_z$, the line integral $\int F.dl$ evaluated along a segment on the x-axis from x=1 to x=2 is

(A) -2.33 (B) 0 (C) 2.33 (D) 7

Answer: (B)

2. The equation $\begin{bmatrix} 2 & -2 \\ 1 & -1 \end{bmatrix}\begin{bmatrix} x_1 \\ x_2 \end{bmatrix} = \begin{bmatrix} 0 \\ 0 \end{bmatrix}$ has

(A) no solution

(B) only one solution $\begin{bmatrix} x_1 \\ x_2 \end{bmatrix} = \begin{bmatrix} 0 \\ 0 \end{bmatrix}$

(C) non-zero unique solution

(D) multiple solutions

Answer: (D)

3. Square roots of $-i$, where $i = \sqrt{-1}$, are

(A) $i, -i$

(B) $\cos\left(-\frac{\pi}{4}\right) + i\sin\left(-\frac{\pi}{4}\right),\ \cos\left(\frac{3\pi}{4}\right) + i\sin\left(\frac{3\pi}{4}\right)$

(C) $\cos\left(\frac{\pi}{4}\right) + i\sin\left(\frac{3\pi}{4}\right),\ \cos\left(\frac{3\pi}{4}\right) + i\sin\left(\frac{\pi}{4}\right)$

(D) $\cos\left(\frac{3\pi}{4}\right) + i\sin\left(-\frac{3\pi}{4}\right),\ \cos\left(-\frac{3\pi}{4}\right) + i\sin\left(\frac{3\pi}{4}\right)$

Answer: (B)

4.

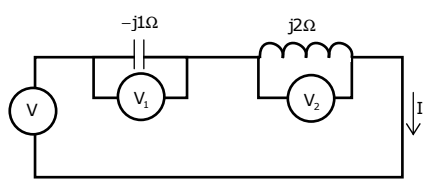

Three moving iron type voltmeters are connected as shown below. Voltmeter readings are V, V_1 and V_2 as indicated. The correct relation among the voltmeter readings is

(A) $V = \frac{V_1}{\sqrt{2}} + \frac{V_2}{\sqrt{2}}$ (B) $V = V_1 + V_2$ (C) $V = V_1V_2$ (D) $V = V_2 - V_1$

Answer: (B)

5. Leakage flux in an induction motor is

(A) flux that leaks through the machine

(B) flux that links both stator and rotor windings

(C) flux that links none of the windings

(D) flux that links the stator winding or the rotor winding but not both

Answer: (D)

6. The angle δ in the swing equation of a synchronous generator is the

(A) angle between stator voltage and current

(B) angular displacement of the rotor with respect to the stator

(C) angular displacement of the stator mmf with respect to a synchronously rotating axis.

(D) angular displacement of an axis fixed to the rotor with respect to a synchronously rotating axis.

Answer: (D)

7.

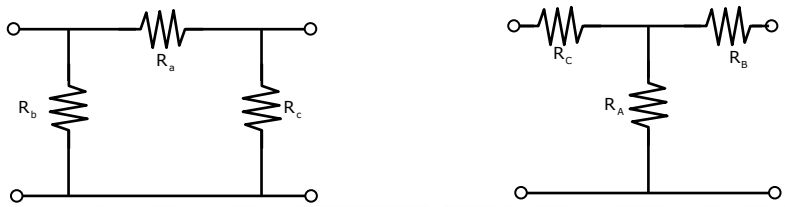

Consider a delta connection of resistors and its equivalent star connection as shown below. If all elements of the delta connection are scaled by a factor k, k>0, the elements of the corresponding star equivalent will be scaled by a factor of

(A) k^2 (B) k (C) $\frac{1}{k}$ (D) $\sqrt{k}$

Answer (B)

GATEFORUM Engineering Success

8. A band-limited signal with a maximum frequency of 5 kHz is to be sampled. According to the sampling theorem, the sampling frequency in kHz which is not valid is

(A) 5 (B) 12 (C) 15 (D) 20

Answer (A)

9. For a periodic signal $v(t) = 30\sin 100t + 10\cos 300t + 6\sin(500t + \frac{\pi}{4})$, the fundamental frequency in radians/s is

(A) 100 (B) 300 (C) 500 (D) 1500

Answer (A)

10. A bulb in a staircase has two switches, one switch being at the ground floor and the other one at the first floor. The bulb can be turned ON and also can be turned OFF by any one of the switches irrespective of the state of the other switch. The logic of switching of the bulb resembles

(A) an AND gate (B) an OR gate (C) an XOR gate (D) a NAND gate

Answer (C)

11.

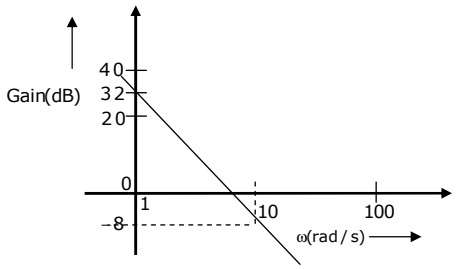

The Bode plot of a transfer function G(s) is shown in the figure below.

The gain $(20\log|G(s)|)$ is 32 dB and -8 dB at 1 radians/s and 10 radians/s respectively. The phase is negative for all ω. Then G(s) is

(A) $\frac{39.8}{s}$ (B) $\frac{39.8}{s^2}$ (C) $\frac{32}{s}$ (D) $\frac{32}{s^2}$

Answer (B)

12.

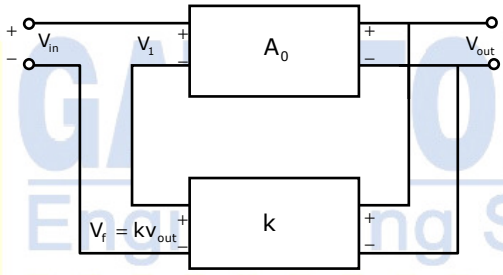

In the feedback network shown below, if the feedback factor k is increased, then the

(A) input impedance increases and other output impedance decreases
(B) input impedance increases and output impedance also increases.
(C) input impedance decreases and output impedance also decreases.
(D) input impedance decreases and output impedance increases.

Answer: (A)

13.

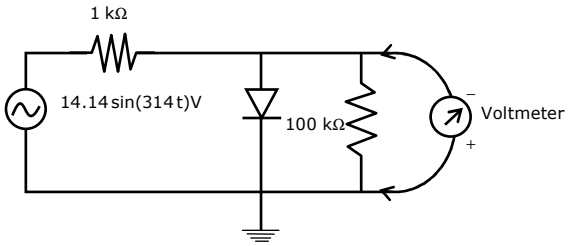

The input impedance of the permanent magnet moving coil (PMMC) voltmeter is infinite. Assuming that the diode shown in the figure below is ideal, the reading of the voltmeter in Volts is

(A) 4.46 (B) 3.15 (C) 2.23 (D) 0

Answer: (A)

14. The curl of the gradient of the scalar field defined by $V = 2x^2y + 3y^2z + 4z^2x$ is

(A) $4xya_x + 6yza_y + 8zxa_z$

(B) $4a_x + 6a_y + 8a_z$

(C) $(4xy + 4z^2)a_x + (2x^2 + 6yz)a_y + (3y^2 + 8zx)a_z$

(D) 0

Answer: (D)

15. A continuous random variable X has a probability density function $f(x) = e^{-x}, 0 < x < \infty$. Then $P\{X > 1\}$ is

(A) 0.368 (B) 0.5 (C) 0.632 (D) 1.0

Answer: (A)

16. The flux density at a point in space is given by $B = 4xa_x + 2kya_y + 8a_z$ Wb/m^2. The value of constant k must be equal to

(A) -2 (B) -0.5 (C) +0.5 (D) +2

Answer: (A)

17. A single-phase transformer has no-load loss of 64 W, as obtained from an open-circuit test. When a short-circuit test is performed on it with 90% of the rated currents flowing in its both LV and HV windings, he measured loss is 81 W. The transformer has maximum efficiency when operated at

(A) 50.0% of the rated current. (B) 64.0% of the rated current.

(C) 80.0% of the rated current. (D) 88.8% of the rated current.

Answer: (C)

18. A single-phase load is supplied by a single-phase voltage source. If the current flowing from the load to the source is $10\angle -150°A$ and if the voltage at the load terminals is $100\angle 60°V$, then the

(A) load absorbs real power and delivers reactive power.

(B) load absorbs real power and absorbs reactive power.

(C) load delivers real power and delivers reactive power.

(D) load delivers real power and absorbs reactive power.

Answer: (B)

19. A source $v_s(t) = V\cos 100\pi t$ has an internal impedance of $(4 + j3)\Omega$. If a purely resistive load connected to this source has to extract the maximum power out of the source, its value in Ω should be

(A) 3 (B) 4 (C) 5 (D) 7

Answer (C)

20. Two systems with impulse responses $h_1(t)$ and $h_2(t)$ are connected in cascade. Then the overall impulse response of the cascaded system is given by
(A) product of $h_1(t)$ and $h_2(t)$
(B) Sum of $h_1(t)$ and $h_2(t)$
(C) Convolution of $h_1(t)$ and $h_2(t)$
(D) subtraction of $h_2(t)$ and $h_1(t)$

Answer (C)

21. Which one of the following statements is NOT TRUE for a continuous time causal and stable LTI system?
(A) All the poles of the system must lie on the left side of the $j\omega$ axis
(B) Zeros of the system can lie anywhere in the s-plane
(C) All the poles must lie within $|s| = 1$
(D) All the roots of the characteristic equation must be located on the left side of the $j\omega$ axis

Answer (C)

22. The impulse response of a system is $h(t) = tu(t)$. For an input $u(t-1)$, the output is
(A) $\frac{t^2}{2}u(t)$
(B) $\frac{t(t-1)}{2}u(t-1)$
(C) $\frac{(t-1)^2}{2}u(t-1)$
(D) $\frac{(t^2-1)}{2}u(t-1)$

Answer (C)

23.

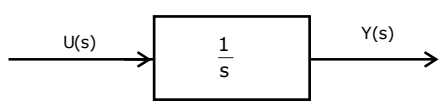

Assuming zero initial condition, the response y(t) of the system given below to a unit step input u(t) is

(A) u(t)
(B) tu(t)
(C) $\frac{t^2}{2}u(t)$
(D) $e^{-t}u(t)$

Answer (B)

24.

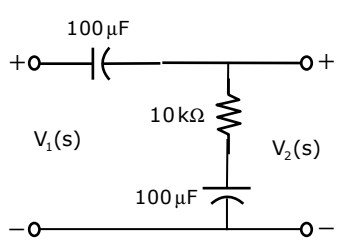

The transfer function $\frac{V_2(s)}{V_1(s)}$ of the circuit shown below is

(A) $\frac{0.5s+1}{s+1}$ (B) $\frac{3s+6}{s+2}$ (C) $\frac{s+2}{s+1}$ (D) $\frac{s+1}{s+2}$

Answer (D)

25.

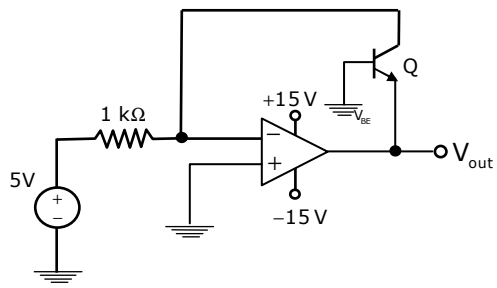

In the circuit shown below what is the output voltage (V_{out}) in Volts if a silicon transistor Q and an ideal op-amp are used?

(A) -15 (B) -0.7 (C) +0.7 (D) +15

Answer (B)

Q. No. 26 – 55 Carry Two Marks Each

26. When the Newton-Raphson method is applied to solve the equation $f(x) = x^3 + 2x - 1 = 0$, the solution at the end of the first iteration with the initial guess value as $x_0 = 1.2$ is

(A) -0.82 (B) 0.49 (C) 0.705 (D) 1.69

Answer: (C)

27. A function $y = 5x^2 + 10x$ is defined over an open interval x = (1,2). Atleast at one point in this interval, dy/dx is exactly

(A) 20 (B) 25 (C) 30 (D) 35

Answer: (B)

28. A 4-pole induction motor, supplied by a slightly unbalanced three-phase 50Hz source, is rotating at 1440 rpm. The electrical frequency in Hz of the induced negative sequence current in the rotor is

(A) 100 (B) 98 (C) 52 (D) 48

Answer: (B)

29.

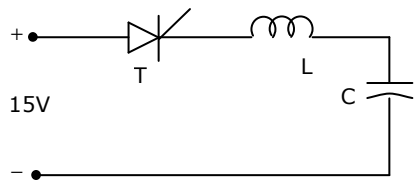

Thyristor T in the figure below is initially off and is triggered with a single pulse of width $10\mu s$. It is given that $L = \left(\frac{100}{\pi}\right)\mu H$ and $C = \left(\frac{100}{\pi}\right)\mu F$. Assuming latching and holding currents of the thyristor are both zero and the initial charge on C is zero, T conducts for

(A) $10\,\mu s$ (B) $50\,\mu s$ (C) $100\,\mu s$ (D) $200\,\mu s$

Answer: (C)

30.

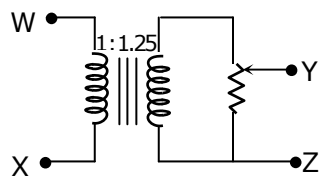

The following arrangement consists of an ideal transformer and an attenuator which attenuates by a factor of 0.8. An ac voltage $V_{WX1} = 100V$ is applied across WX to get an open circuit voltage across YZ. Next, an ac voltage $V_{YZ2} = 100V$ is applied across YZ to get an open circuit voltage V_{WX2} across WX. Then, $\frac{V_{YZ1}}{V_{WX1}}$, $\frac{V_{WX2}}{V_{YZ2}}$ are respectively,

(A) 125/100 and 80/100 (B) 100/100 and 80/100
(C) 100/100 and 100/100 (D) 80/100 and 80/100

Answer (C)

31. Two magnetically uncoupled inductive coils have Q factors q_1 and q_2 at the chosen operating frequency. Their respective resistances are R_1 and R_2. When connected in series, their effective Q factor at the same operating frequency is

(A) $q_1R_1 + q_2R_2$ (B) $q_1/R_1 + q_2/R_2$
(C) $(q_1R_1 + q_2R_2)/(R_1 + R_2)$ (D) $q_1R_2 + q_2R_1$

Answer (C)

32. The impulse response of a continuous time system is given by $h(t) = \delta(t-1) + \delta(t-3)$. The value of the step response at t = 2 is

(A) 0 (B) 1 (C) 2 (D) 3

Answer (B)

33.

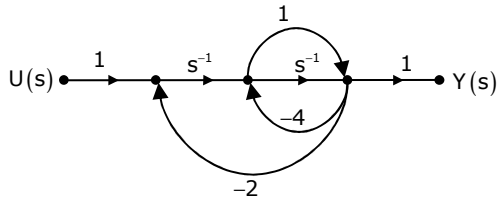

The signal flow graph for a system is given below. The Transfer function, $\frac{Y(s)}{U(s)}$ for the system is

(A) $\frac{s+1}{5s^2+6s+2}$ (B) $\frac{s+1}{s^2+6s+2}$ (C) $\frac{s+1}{s^2+4s+2}$ (D) $\frac{1}{5s^2+6s+2}$

Answer (A)

34.

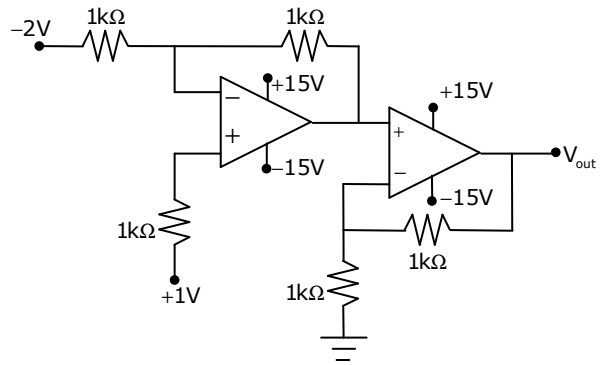

In the circuit shown below the op-amps are ideal. Then V_{out} in Volts is

(A) 4 (B) 6 (C) 8 (D) 10

Answer (C)

35.

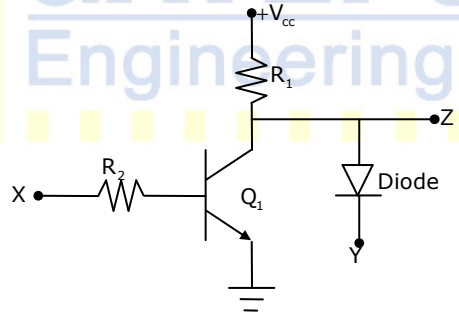

In the circuit shown below, Q_1 has negligible collector-to-emitter saturation voltage and the diode drops negligible voltage across it under forward bias. If V_{cc} is +5V, X and Y are digital signals with 0V as logic 0 and V_{oc} as logic 1, then the Boolean expression for Z is

(A) XY (B) $\overline{X}Y$ (C) $X\overline{Y}$ (D) $\overline{XY}$

Answer: (B)

36.

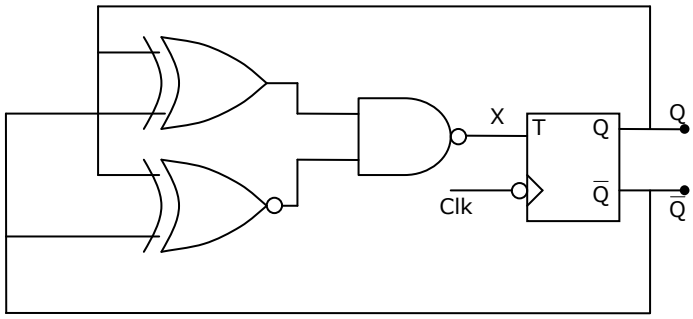

The clock frequency applied to the digital circuit shown in the figure below is 1kHz. If the initial state of the output of the flip-flop is 0, then the frequency of the output waveform Q in kHz is

(A) 0.25

(B) 0.5

(C) 1

(D) 2

Answer: (B)

37. $\oint \frac{z^2-4}{z^2+4}dz$ evaluated anticlockwise around the circle $|z-i|=2$, where $i=\sqrt{-1}$, is

(A) -4π (B) 0 (C) $2+\pi$ (D) $2+2i$

Answer: (A)

38. A Matrix has eigenvalues -1 and -2. The corresponding eigenvectors are $\begin{bmatrix}1\\-1\end{bmatrix}$ and $\begin{bmatrix}1\\-2\end{bmatrix}$ respectively. The matrix is

(A) $\begin{bmatrix}1 & 1\\-1 & -2\end{bmatrix}$ (B) $\begin{bmatrix}1 & 2\\-2 & -4\end{bmatrix}$ (C) $\begin{bmatrix}-1 & 0\\0 & -2\end{bmatrix}$ (D) $\begin{bmatrix}0 & 1\\-2 & -3\end{bmatrix}$

Answer: (D)

39. A dielectric slab with 500mm x 500mm cross-section is 0.4m long. The slab is subjected to a uniform electric field of $E=6a_x+8a_y kV/mm$. The relative permittivity of the dielectric material is equal to 2. The value of constant ε_0 is $8.85\times10^{-12}F/m$. The energy stored in the dielectric in Joules is

(A) 8.85×10^{-11} (B) 8.85×10^{-5} (C) 88.5 (D) 885

Answer: (B)

40. For a power system network with n nodes, Z_{33} of its bus impedance matrix is j0.5 per unit. The voltage at node 3 is $1.3\angle-10^o$ per unit. If a capacitor having reactance of –j3.5 per unit is now added to the network between node 3 and the reference node, the current drawn by the capacitor per unit is

(A) $0.325\angle-100^o$ (B) $0.325\angle80^o$ (C) $0.371\angle-100^o$ (D) $0.433\angle80^o$

Answer: (D)

41.

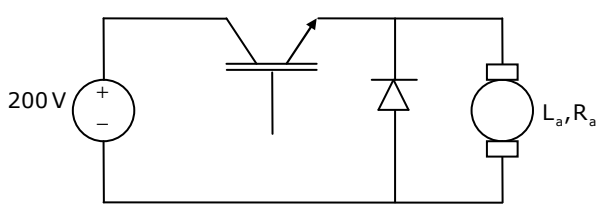

The separately excited dc motor in the figure below has a rated armature current of 20A and a rated armature voltage of 150V. An ideal chopper switching at 5 kHz is used to control the armature voltage. If $L_a=0.1mH$, $R_a=1\Omega$, neglecting armature reaction, the duty ratio of the chopper to obtain 50% of the rated torque at the rated speed and the rated field current is

(A) 0.4 (B) 0.5 (C) 0.6 (D) 0.7

Answer: (D)

42.

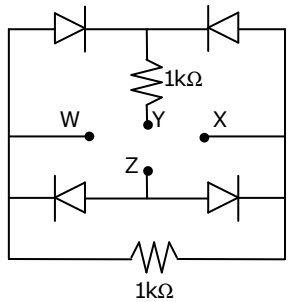

A voltage 1000 sin ωt Volts is applied across YZ. Assuming ideal diodes, the voltage measured across WX in Volts is

(A) A sinωt
(B) $(\sin\omega t + |\sin\omega t|)/2$
(C) $(\sin\omega t - |\sin\omega t|)/2$
(D) 0 for all t

Answer: (D)

43.

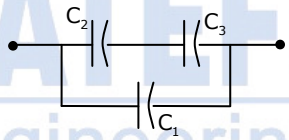

Three capacitors C_1, C_2, and C_3 whose values are 10μF, 5μF and 2μF respectively, have breakdown voltages of 10V, 5V and 2V respectively. For the interconnection shown, the maximum safe voltage in Volts that can be applied across the combination and the corresponding total charge in μC stored in the effective capacitance across the terminals are respectively

(A) 2.8 and 36 (B) 7 and 119 (C) 2.8 and 32 (D) 7 and 80

Answer (C)

44.

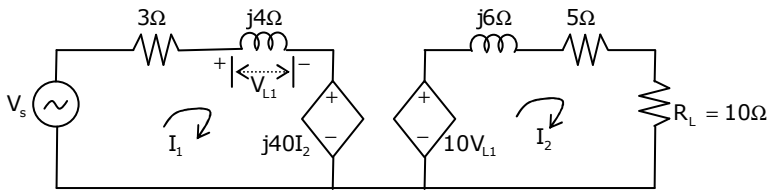

In the circuit shown below, if the source voltage $V_s = 100\angle 53.13^o$ V, then the Thevenin's equivalent voltage in volts as seen by the load resistance R_L is

(A) $100\angle 90^o$ (B) $800\angle 0^o$ (C) $800\angle 90^o$ (D) $100\angle 60^o$

Answer (C)

45.

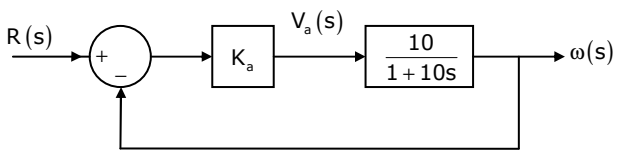

The open loop transfer function of a dc motor is given as $\frac{\omega(s)}{V_a(s)} = \frac{10}{1+10s}$. When connected in feedback as shown below, the approximate value of K_a that will reduce the time constant of the closed loop system by one hundred times as compared to that of the open loop system is

(A) 1 (B) 5 (C) 10 (D) 100

Answer (C)

46.

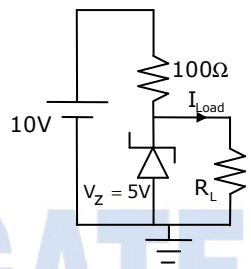

In the circuit shown below, the knee current of the ideal Zener diode is 10mA. To maintain 5V across R_L, the minimum value of R_L in Ω and the minimum power rating of the Zener diode in mW respectively are

(A) 125 and 125 (B) 125 and 250

(C) 250 and 125 (D) 250 and 250

Answer: (B)

47.

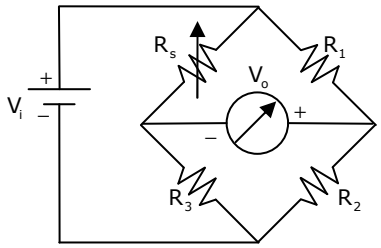

A strain gauge forms one arm of the bridge shown in the figure below and has a nominal resistance without any load as $R_s = 300\Omega$. Other bridge resistances are $R_1 = R_2 = R_3 = 300\Omega$. The maximum permissible current through the strain gauge is 20mA. During certain measurement when the bridge is excited by maximum permissible voltage and the strain gauge resistance is increased by 1% over the nominal value, the output voltage V_o in mV is

(A) 56.02 (B) 40.83 (C) 29.85 (D) 10.02

Answer: (C)

Common Data Questions: 48 & 49

The state variable formulation of a system is given as

$$\begin{bmatrix} \dot{x}_1 \\ \dot{x}_2 \end{bmatrix} = \begin{bmatrix} -2 & 0 \\ 0 & -1 \end{bmatrix} \begin{bmatrix} x_1 \\ x_2 \end{bmatrix} + \begin{bmatrix} 1 \\ 1 \end{bmatrix} u, \; x_1(0) = 0, \; x_2(0) = 0 \text{ and } y = \begin{bmatrix} 1 & 0 \end{bmatrix} \begin{bmatrix} x_1 \\ x_2 \end{bmatrix}$$

48. The response $y(t)$ to the unit step input is

(A) $\frac{1}{2} - \frac{1}{2}e^{-2t}$ (B) $1 - \frac{1}{2}e^{-2t} - \frac{1}{2}e^{-t}$ (C) $e^{-2t} - e^{-t}$ (D) $1 - e^{-t}$

Answer: (A)

49. The system is

(A) controllable but not observable

(B) not controllable but observable

(C) both controllable and observable

(D) both not controllable and not observable

Answer: (A)

Common Data Questions: 50 & 51

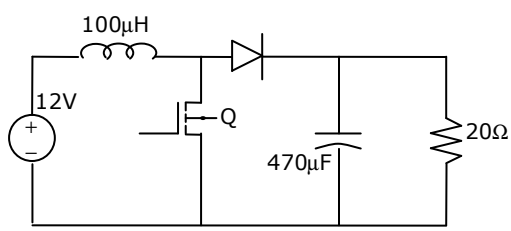

In the figure shown below, the chopper feeds a resistive load from a battery source. MOSFET Q is switched at 250 kHz, with a duty ratio of 0.4. All elements of the circuit are assumed to be ideal

50. The Peak to Peak source current ripple in amps is

(A) 0.96 (B) 0.144 (C) 0.192 (D) 0.288

Answer: (C)

51. The average source current in Amps in steady-state is

(A) 3/2 (B) 5/3 (C) 5/2 (D) 15/4

Answer: (B)

Linked Answer Questions: Q.52 to Q.55 Carry Two Marks Each

Statement for Linked Answer Questions: 52 & 53

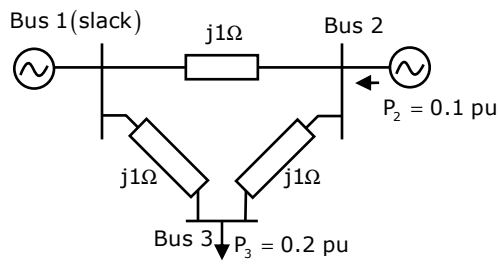

In the following network, the voltage magnitudes at all buses are equal to 1 pu, the voltage phase angles are very small, and the line resistances are negligible. All the line reactances are equal to j1 Ω

52. The voltage phase angles in rad at buses 2 and 3 are

(A) $\theta_2 = -0.1,\ \theta_3 = -0.2$ (B) $\theta_2 = 0,\ \theta_3 = -0.1$

(C) $\theta_2 = 0.1,\ \theta_3 = 0.1$ (D) $\theta_2 = 0.1,\ \theta_3 = 0.2$

Answer: (C)

53. If the base impedance and the line-to line base voltage are 100 ohms and 100kV respectively, then the real power in MW delivered by the generator connected at the slack bus is

(A) -10 (B) 0 (C) 10 (D) 20

Answer: (C)

Statement for Linked Answer Questions: 54 & 55

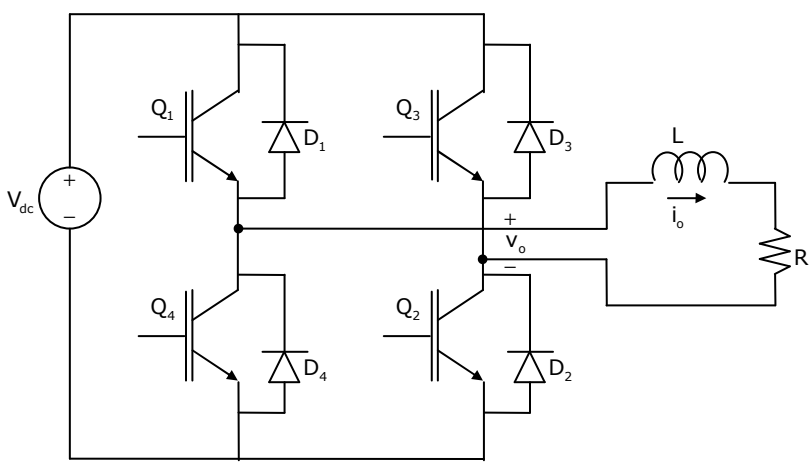

The Voltage Source Inverter (VSI) shown in the figure below is switched to provide a 50Hz, square wave ac output voltage v_o across an RL load. Reference polarity of v_o and reference direction of the output current i_o are indicated in the figure. It is given that R = 3 ohms, L = 9.55mH.

54. In the interval when $v_o < 0$ and $i_o > 0$ the pair of devices which conducts the load current is

(A) Q_1, Q_2 (B) Q_3, Q_4 (C) D_1, D_2 (D) D_3, D_4

Answer: (D)

55. Appropriate transition i.e., Zero Voltage Switching (ZVS) / Zero Current Switching (ZCS) of the IGBTs during turn-on / turn-off is

(A) ZVS during turn off (B) ZVS during turn-on

(C) ZCS during turn off (D) ZCS during turn-on

Answer: (D)

Q. No. 56 – 60 Carry One Mark Each

56. Choose the grammatically CORRECT sentence:

(A) Two and two add four (B) Two and two become four

(C) Two and two are four (D) Two and two make four

Answer: (D)

57. Statement: You can always give me a ring whenever you need.

Which one of the following is the best inference from the above statement?

(A) Because I have a nice caller tune

(B) Because I have a better telephone facility

(C) Because a friend in need in a friend indeed

(D) Because you need not pay towards the telephone bills when you give me a ring

Answer: (C)

58. In the summer of 2012, in New Delhi, the mean temperature of Monday to Wednesday was 41ºC and of Tuesday to Thursday was 43ºC. If the temperature on Thursday was 15% higher than that of Monday, then the temperature in ºC on Thursday was

(A) 40 (B) 43 (C) 46 (D) 49

Answer: (C)

Explanations:- Let the temperature of Monday be T_M

Sum of temperatures of Tuesday and Wednesday = T and

Temperature of Thursday $=T_{Th}$

Now, $T_m + T = 41 \times 3 = 123$

& $T_{th} + T = 43 \times 3 = 129$

$\therefore T_{Th} - T_m = 6$, Also $T_{Th} = 1.15T_m$

$\therefore 0.15T_m = 6 \Rightarrow T_m = 40$

$\therefore$ Temperature of thursday $= 40 + 6 = 46^{O}C$

59. Complete the sentence:
Dare _____ mistakes.
(A) commit (B) to commit (C) committed (D) committing

Answer: (B)

60. They were requested not to quarrel with others.
Which one of the following options is the closest in meaning to the word quarrel?
(A) make out (B) call out (C) dig out (D) fall out

Answer: (D)

Q. No. 61 – 65 Carry Two Marks Each

61. A car travels 8 km in the first quarter of an hour, 6 km in the second quarter and 16km in the third quarter. The average speed of the car in km per hour over the entire journey is
(A) 30 (B) 36 (C) 40 (D) 24

Answer: (C)

Explanations:-Average speed = $\frac{\text{Total distance}}{\text{Total time}}$

$$= \frac{8+6+16}{\frac{1}{4}+\frac{1}{4}+\frac{1}{4}} = 40\,\text{km/hr}$$

62. Find the sum to n terms of the series 10 + 84 + 734 + …
(A) $\frac{9(9^n+1)}{10}+1$ (B) $\frac{9(9^n-1)}{8}+1$ (C) $\frac{9(9^n-1)}{8}+n$ (D) $\frac{9(9^n-1)}{8}+n^2$

Answer: (D)

Explanations:-Using the answer options, substitute n = 2. The sum should add up to 94

63. Statement: There were different streams of freedom movements in colonial India carried out by the moderates, liberals, radicals, socialists, and so on.
Which one of the following is the best inference from the above statement?
(A) The emergence of nationalism in colonial India led to our Independence
(B) Nationalism in India emerged in the context of colonialism
(C) Nationalism in India is homogeneous
(D) Nationalism in India is heterogeneous

Answer: (D)

64. The set of values of p for which the roots of the equation $3x^2+2x+p(p-1)=0$ are of opposite sign is
(A) $(-\infty,0)$ (B) $(0,1)$ (C) $(1,\infty)$ (D) $(0,\infty)$

Answer: (B)

65. What is the chance that a leap year, selected at random, will contain 53 Sundays?

(A) 2/7 (B) 3/7 (C) 1/7 (D) 5/7

Answer: (A)

Explanations:-There are 52 complete weeks in a calendar year $\simeq 852 \times 7 = 364$ days

Number of days in a leap year = 366

$\therefore$ Probability of 53 Saturdays = $\frac{2}{7}$

GATEFORUM Engineering Success